Spring 1: Week 6 Name: _____

How much are these coins worth?

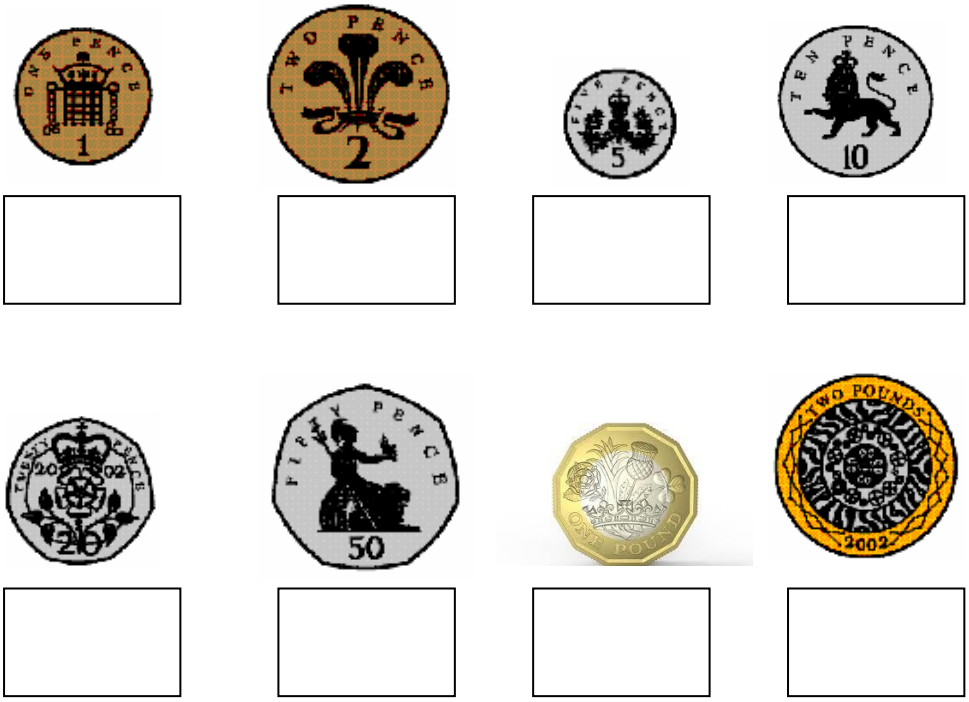

Draw some coins you could use to make 10p

What coins could you use to buy these items?

2p 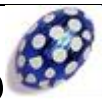	3p 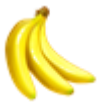
4p 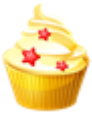	10p 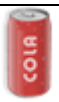
12p 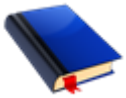	6p 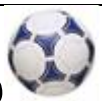

How many 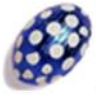 could you buy with 10p?_____