Spring 1: Week 6 Name: _____

How much are these coins worth?

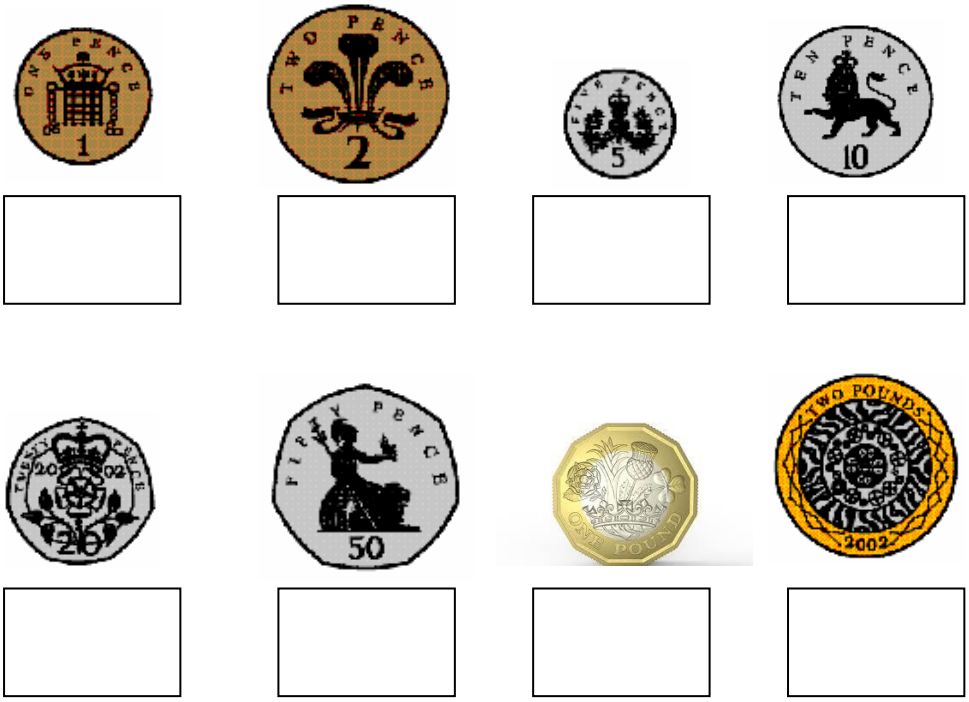

Draw some coins you could use to make 20p

What coins could you use to buy these items?

2p 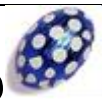	7p 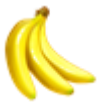
4p 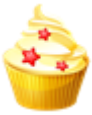	16p 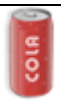
15p 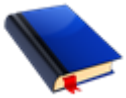	12p 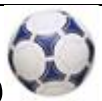

How many 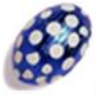 could you buy with 10p?_____