Spring 1: Week 6 Name: _____

How much are these coins worth?

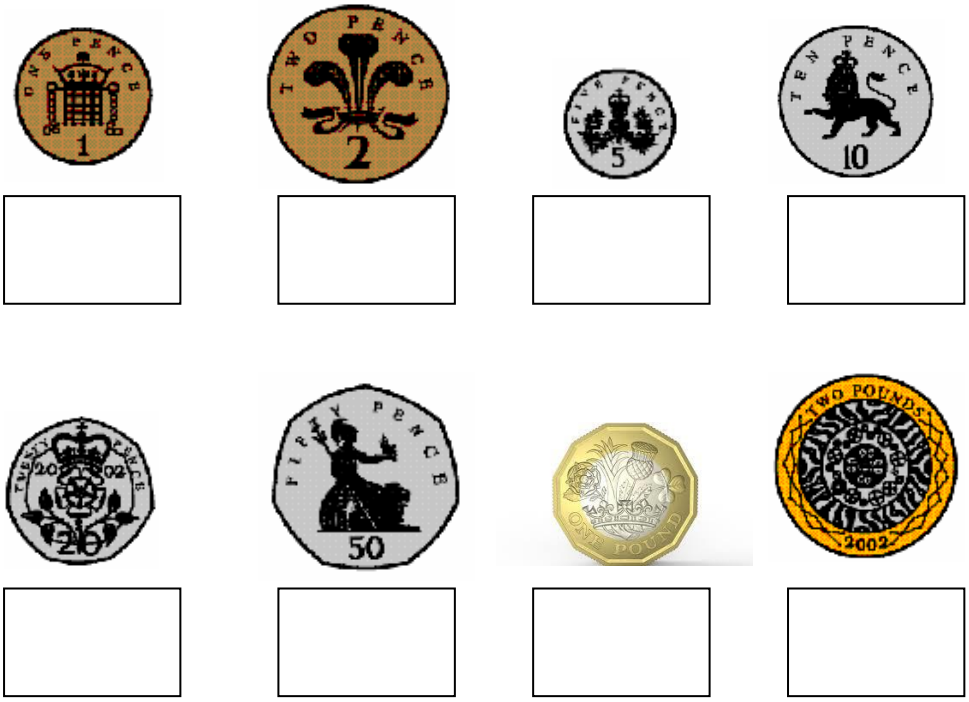

Draw some coins you could use to make 70p

What coins could you use to buy these items?

4p 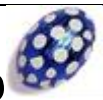	18p 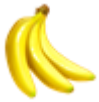
25p 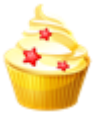	30p 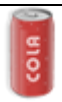
43p 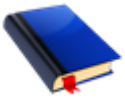	49p 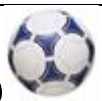

How many 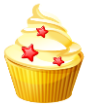 could you buy with 50p?_____